TBAT: describe turns including three quarter turns

Put angle on a straight line	
Quarter turn – one right angle turn	
Half turn – two right angle turns	
More than half – three quarter turns	

Looking at the pictures below say whether the statement is true or false

Picture	Statement	True or False
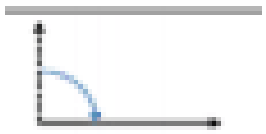	Quarter turn	
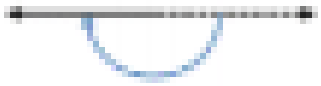	Half turn	
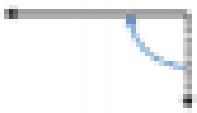	Three quarter turn	
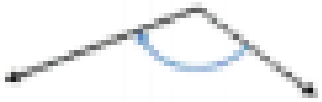	Three quarter turn	
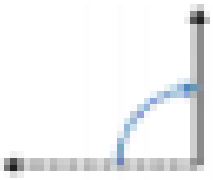	Quarter turn	
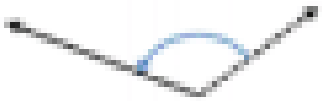	Half turn	