Six in Six – B

Convert 3 hours into minutes.	
What time is it? 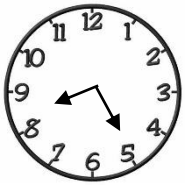	
Calculate the perimeter? 38cm 17cm 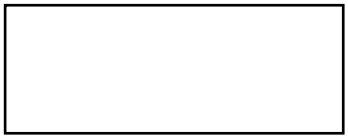	
789 ÷ 10 =	
7 x 12 =	
3.349 + 8.384 =	
$\frac{5}{9}$ of 27	
3892 - 913 =	
576 x 9 =	
988 ÷ 7 =	

Six in Six – B

Convert 3 hours into minutes.	180 minutes
What time is it? 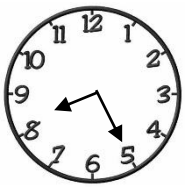	8.25 or 25 past 8
Calculate the perimeter? 38cm 17cm 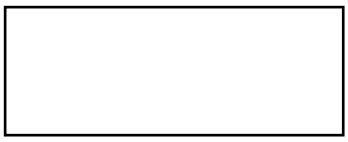	110cm
789 ÷ 10 =	78.9
7 x 12 =	84
3.349 + 8.384 =	11.733
$\frac{5}{9}$ of 27	15
3892 - 913 =	2979
576 x 9 =	5184
988 ÷ 7 =	141 r1