Six in Six – B

Convert 3 ½ hours into minutes.	
What time is it? 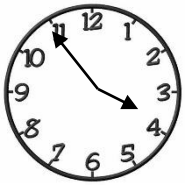	
Calculate the perimeter? 64cm 23cm	
987 ÷ 100 =	
7 x 12 =	
Write the following time in the 24 hour clock: 5.30pm	
$\frac{4}{9}$ of 54	
8734 - 2133 =	
394 x 9 =	
853 ÷ 4 =	

Answers

Convert 3 ½ hours into minutes.	240 minutes
What time is it? 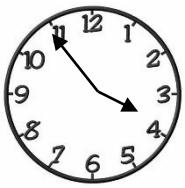	3.55 or five to four
Calculate the perimeter? 64cm 23cm 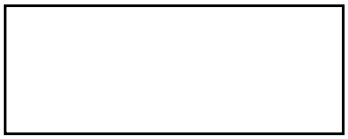	174cm
987 ÷ 100 =	9.87
7 x 12 =	84
Write the following time in the 24 hour clock: 5.30pm	17:30
$\frac{4}{9}$ of 54	24
8734 - 2133 =	6601
394 x 9 =	3546
853 ÷ 4 =	213 r1