Six in Six – B

Convert 2 ½ hours into minutes.	
What time is it? 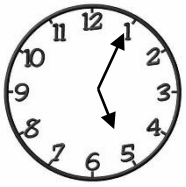	
Calculate the perimeter? 54cm 12cm 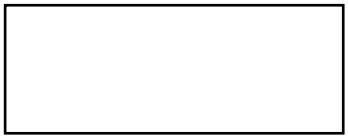	
987 ÷ 10 =	
8 x 12 =	
Write the following time in the 24 hour clock: 4.30pm	
$\frac{3}{9}$ of 36	
8374 - 2133 =	
245 x 9 =	
465 ÷ 4 =	

Answers

Convert 2 ½ hours into minutes.	150 minutes
What time is it? 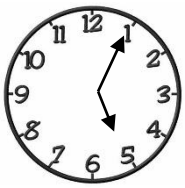	5.05 or 5 past 5
Calculate the perimeter? 54cm 12cm 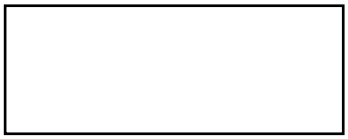	132cm
987 ÷ 10 =	98.7
8 x 12 =	96
Write the following time in the 24 hour clock: 4.30pm	16:30
$\frac{3}{9}$ of 36	12
8374 - 2133 =	6241
245 x 9 =	2205
465 ÷ 4 =	116 r1