Six in Six – B

Convert 5 ½ hours into minutes.	
What time is it? 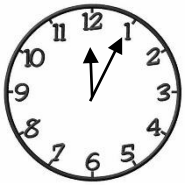	
Calculate the perimeter? 38cm 27cm 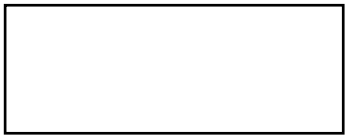	
784 ÷ 10 =	
10 x 12 =	
Write the following time in the 24 hour clock: 8.45pm	
$\frac{4}{9}$ of 54	
7856 - 953 =	
678 x 9 =	
919 ÷ 7 =	

Answers

Convert 5 ½ hours into minutes.	330 minutes
What time is it? 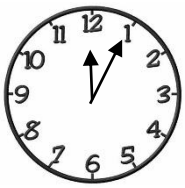	12.05 or five past 12
Calculate the perimeter? 38cm 27cm 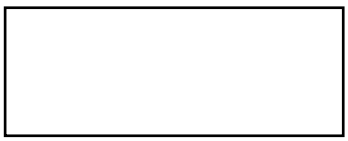	130cm
784 ÷ 10 =	78.4
10 x 12 =	120
Write the following time in the 24 hour clock: 8.45pm	20:45
$\frac{4}{9}$ of 54	24
7856 - 953 =	6903
678 x 9 =	6102
919 ÷ 7 =	131 r2