Six in Six – B

Convert 4 ½ hours into minutes.	
What time is it? 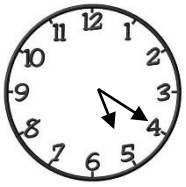	
Calculate the perimeter? 35cm 24cm 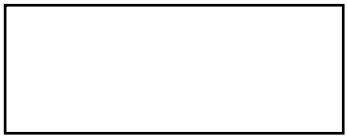	
678 ÷ 10 =	
9 x 12 =	
Write the following time in the 24 hour clock: 7.30pm	
$\frac{3}{9}$ of 45	
7653 - 781 =	
456 x 9 =	
969 ÷ 8 =	

Answers

Convert 4 ½ hours into minutes.	270 minutes
What time is it? 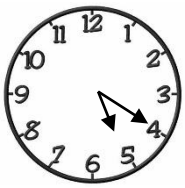	5.20 or twenty past five
Calculate the perimeter? 35cm 24cm 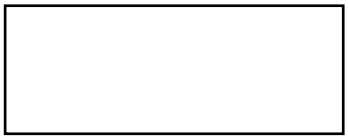	118cm
678 ÷ 10 =	67.8
9 x 12 =	108
Write the following time in the 24 hour clock: 7.30pm	19:30
$\frac{3}{9}$ of 45	15
7653 - 781 =	6872
456 x 9 =	4104
969 ÷ 8 =	121 r1