Six in Six – B

Convert 180 minutes into hours.	
What time is it? 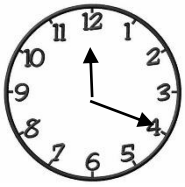	
Calculate the perimeter? 56cm 42cm 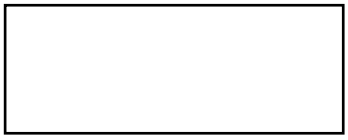	
987 ÷ 100 =	
12 x 12 =	
Write the following time in the 24 hour clock: 11.50pm	
$\frac{7}{8}$ of 48	
78.54 – 8.13 =	
567 x 6 =	
968 ÷ 6 =	

Answers

Convert 180 minutes into hours.	3 hours
What time is it? 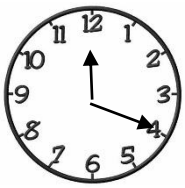	12:20 or twenty past twelve
Calculate the perimeter? 56cm 42cm 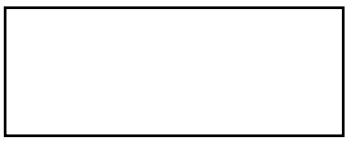	196cm
987 ÷ 100 =	9.87
12 x 12 =	144
Write the following time in the 24 hour clock: 11.50pm	23:50
$\frac{7}{8}$ of 48	42
78.54 – 8.13 =	70.41
567 x 6 =	3402
968 ÷ 6 =	161 r2